Paper Reference(s) 1BI0/2H
Pearson Edexcel Level 1/Level 2 GCSE (9–1)

Biology
PAPER 2
Higher Tier

Diagram Booklet

Y69321A

Pearson

INSTRUCTIONS

THIS DIAGRAM BOOKLET MUST NOT BE RETURNED WITH THE QUESTION PAPER AT THE END OF THE EXAMINATION.

Contents

Page	
4	Question 1(b)
5	Question 2(a)
6	Question 2(b)
7	Question 3(a)
8	Question 4(a)
9	Question 4(b)
10	Question 4(c)(ii)
11	Question 5(b)
12	Question 6(c)
13	Question 7(a)
14	Question 8(a)(iii)
15	Question 9(a)
16	Question 10(b)(ii)

Question 1(b)

FIGURE 1

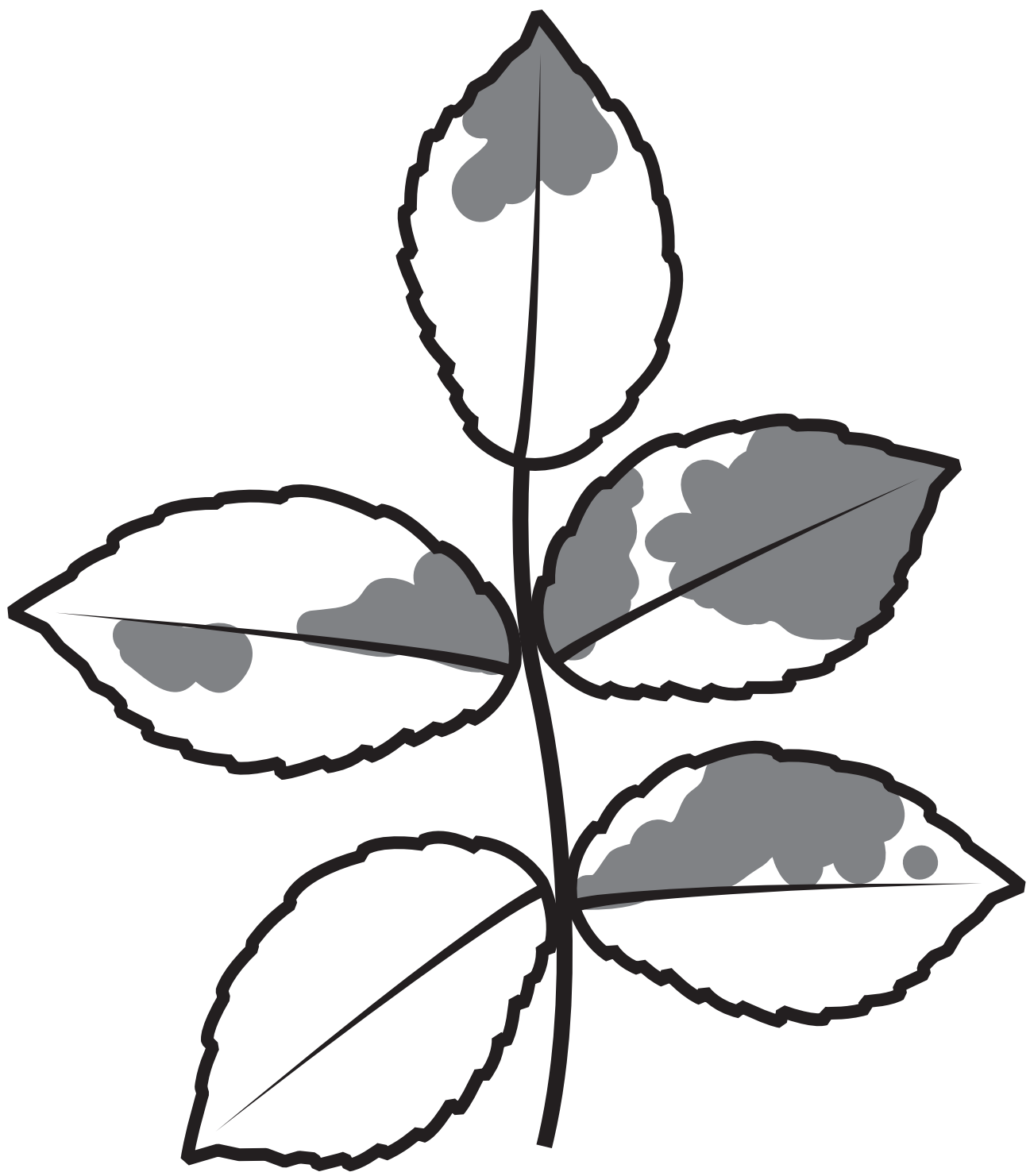

Question 2(a)

FIGURE 2

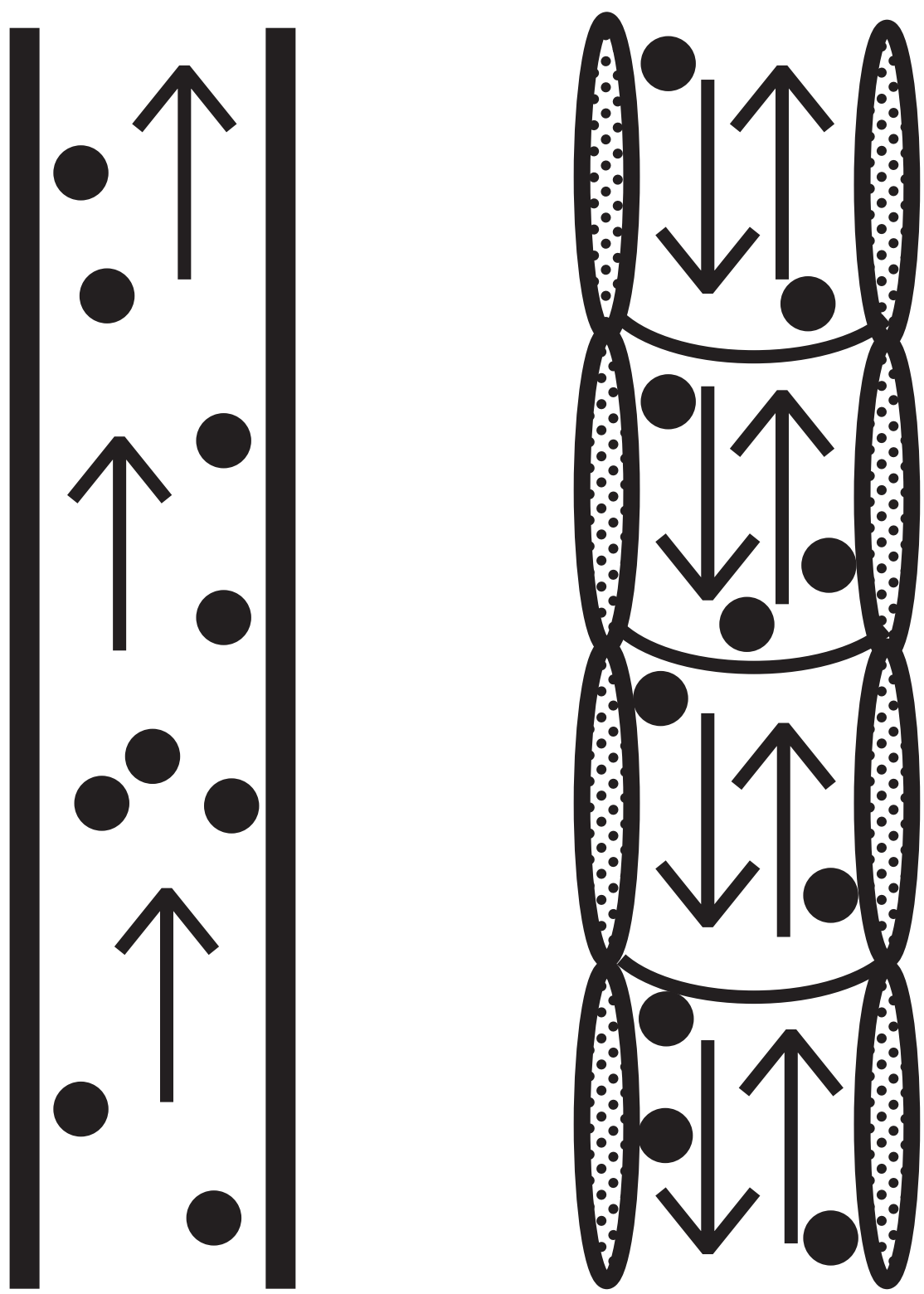

Question 2(b)

FIGURE 3

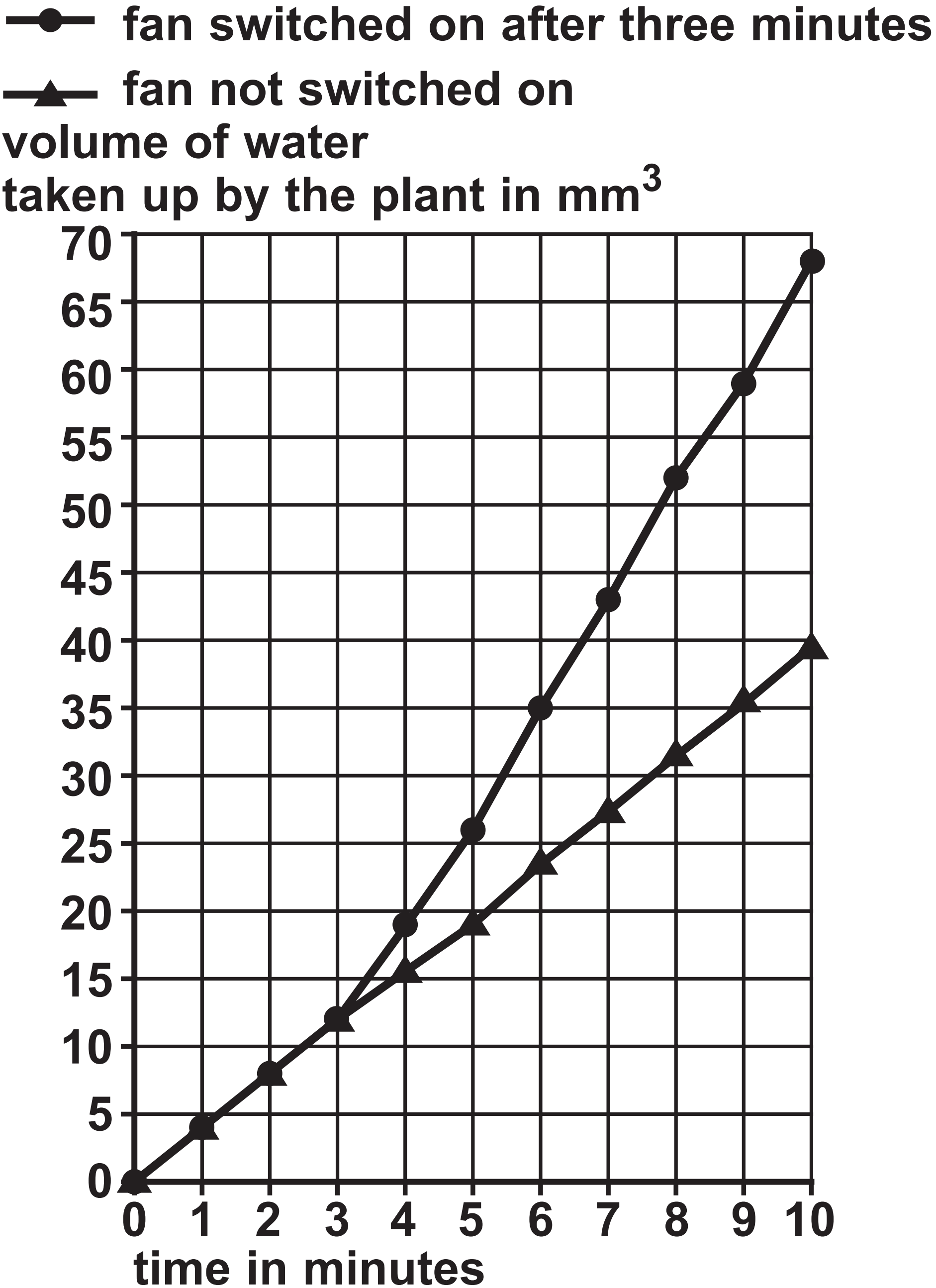

Question 3(a)

FIGURE 4

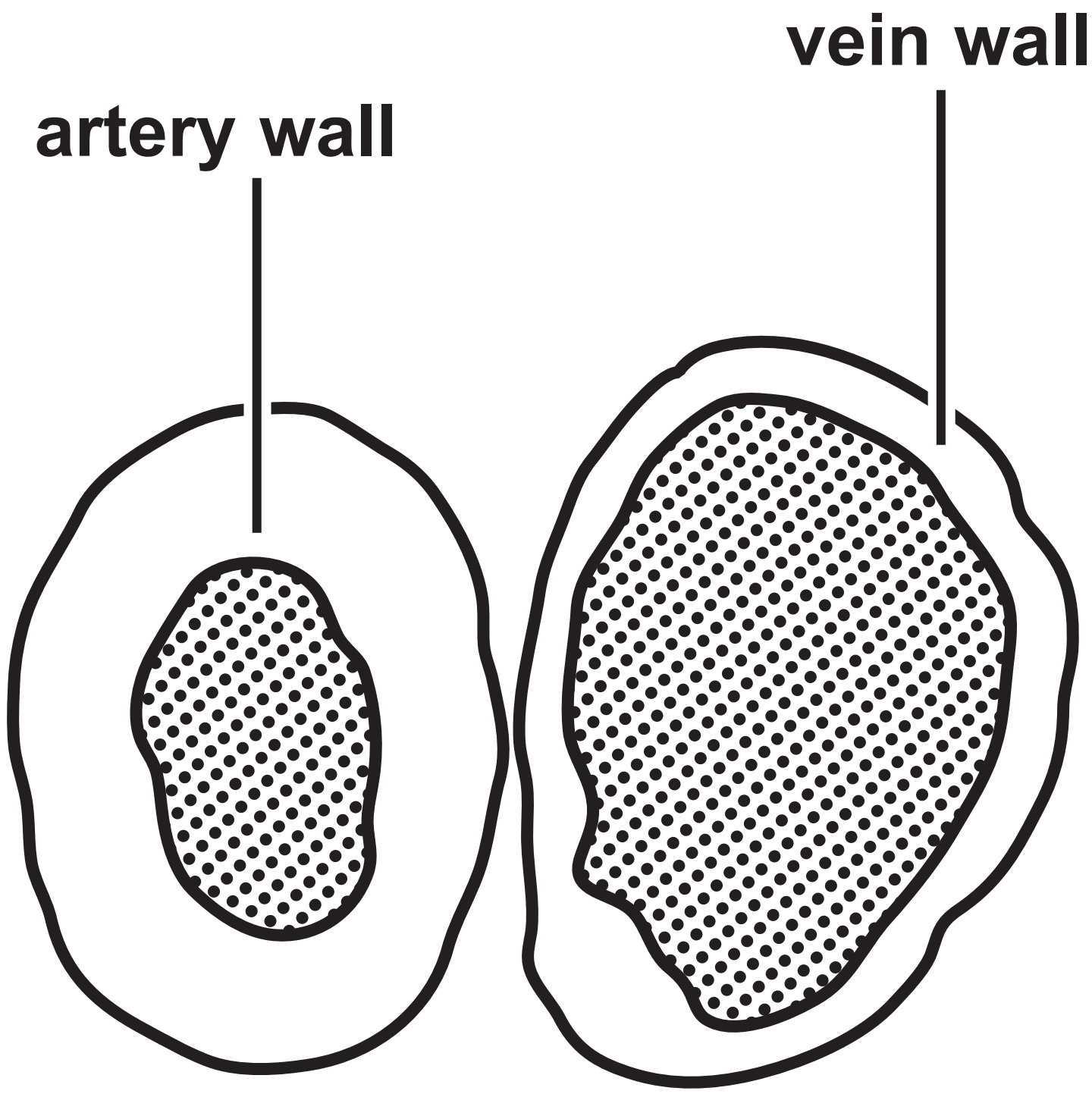

Question 4(a)

FIGURE 5

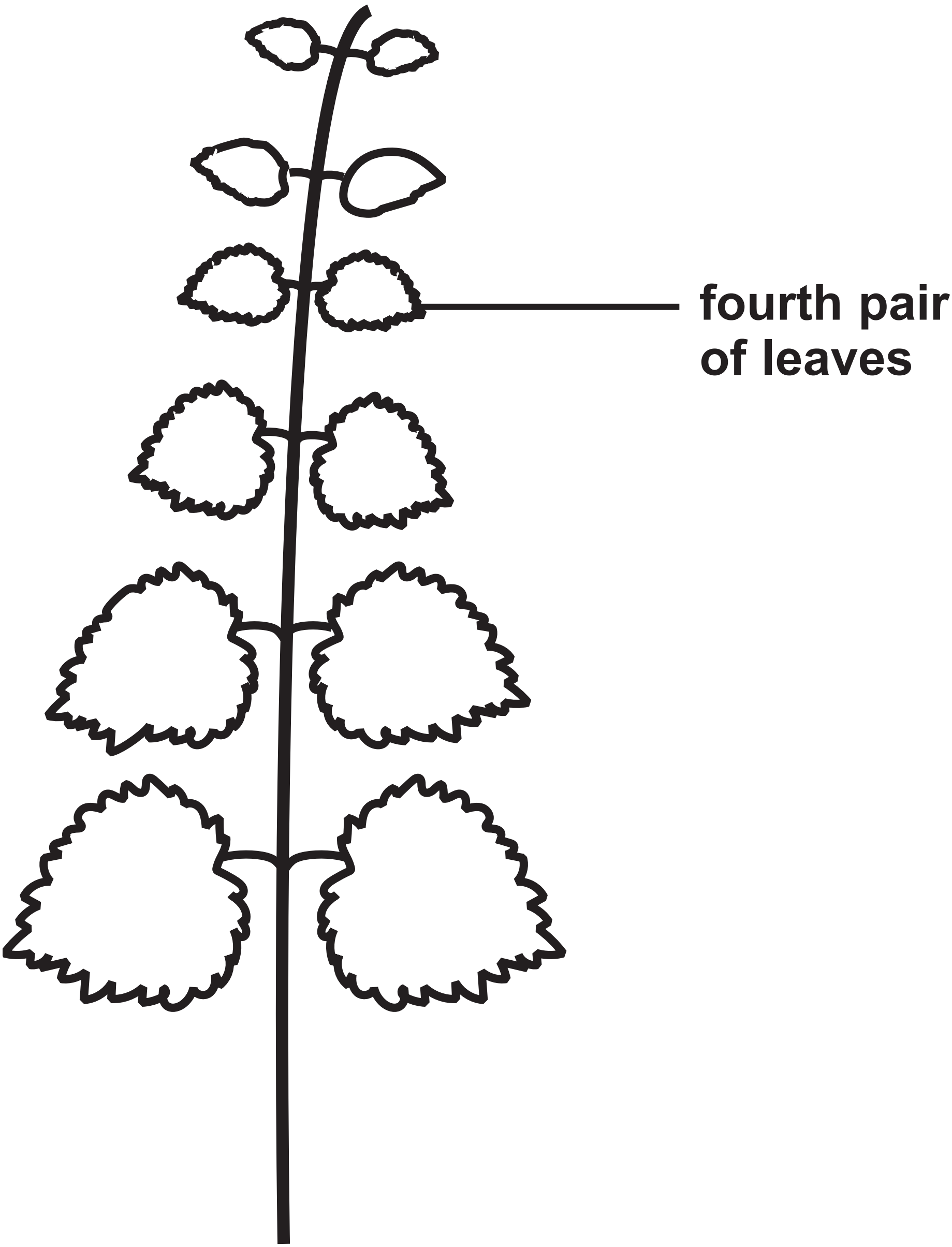

Question 4(b)

FIGURE 6

nettle plant	width of the leaf in millimetres (mm)	
	area A (in shade)	area B (in sunlight)
1	45	33
2	50	25
3	48	27
4	52	48
5	47	28
mean	48	28

Question 4(c)(ii)

FIGURE 7

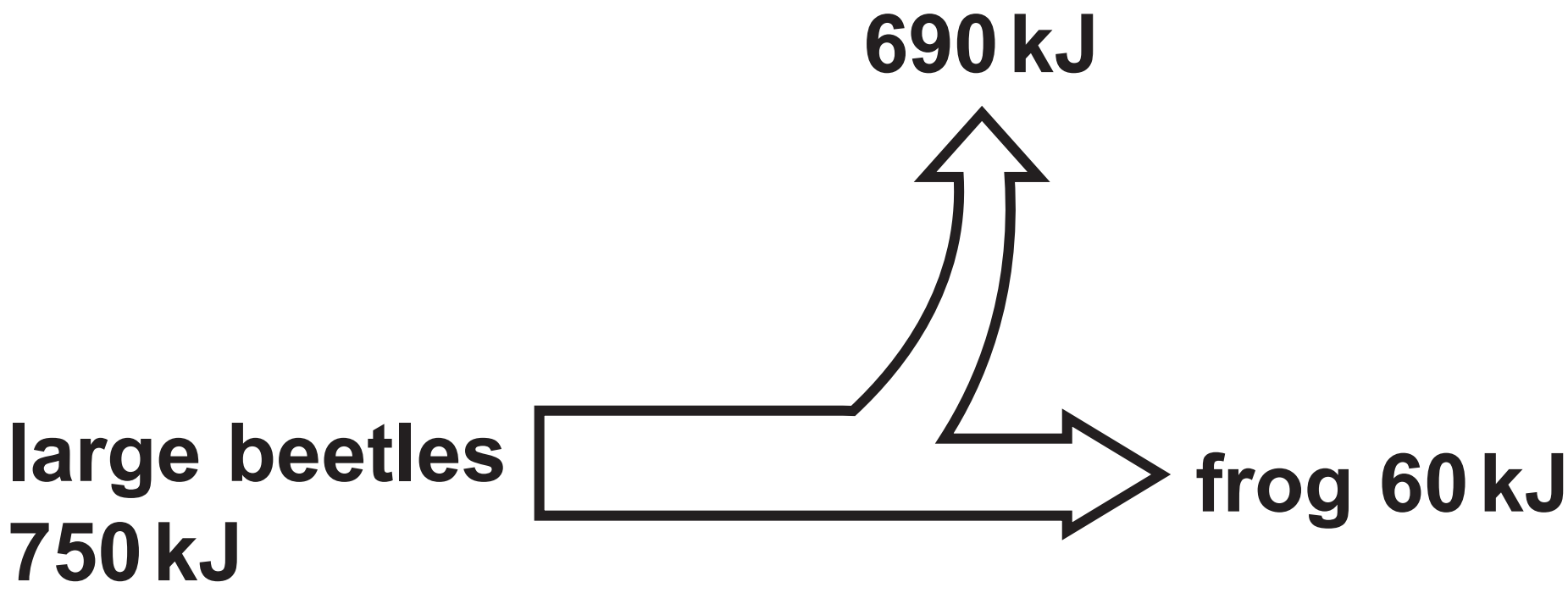

Question 5(b)

FIGURE 9

	X		Y	
dead animals and plants	$\longrightarrow$	ammonia	$\longrightarrow$	nitrates

Question 6(c)

FIGURE 10

blood test	woman's result	normal range
TSH level	5·6 mU/l	0·4 to 4·9 mU/l
thyroxine level	27·5 pmol/l	9·0 to 21·0 pmol/l
red blood cell count	$5{\cdot}2 \times 10^6$ cells/μl	$4{\cdot}2$ to $5{\cdot}4 \times 10^6$ cells/μl
glucose level	82·0 mg/dl	72·0 to 99·0 mg/dl

Question 7(a)

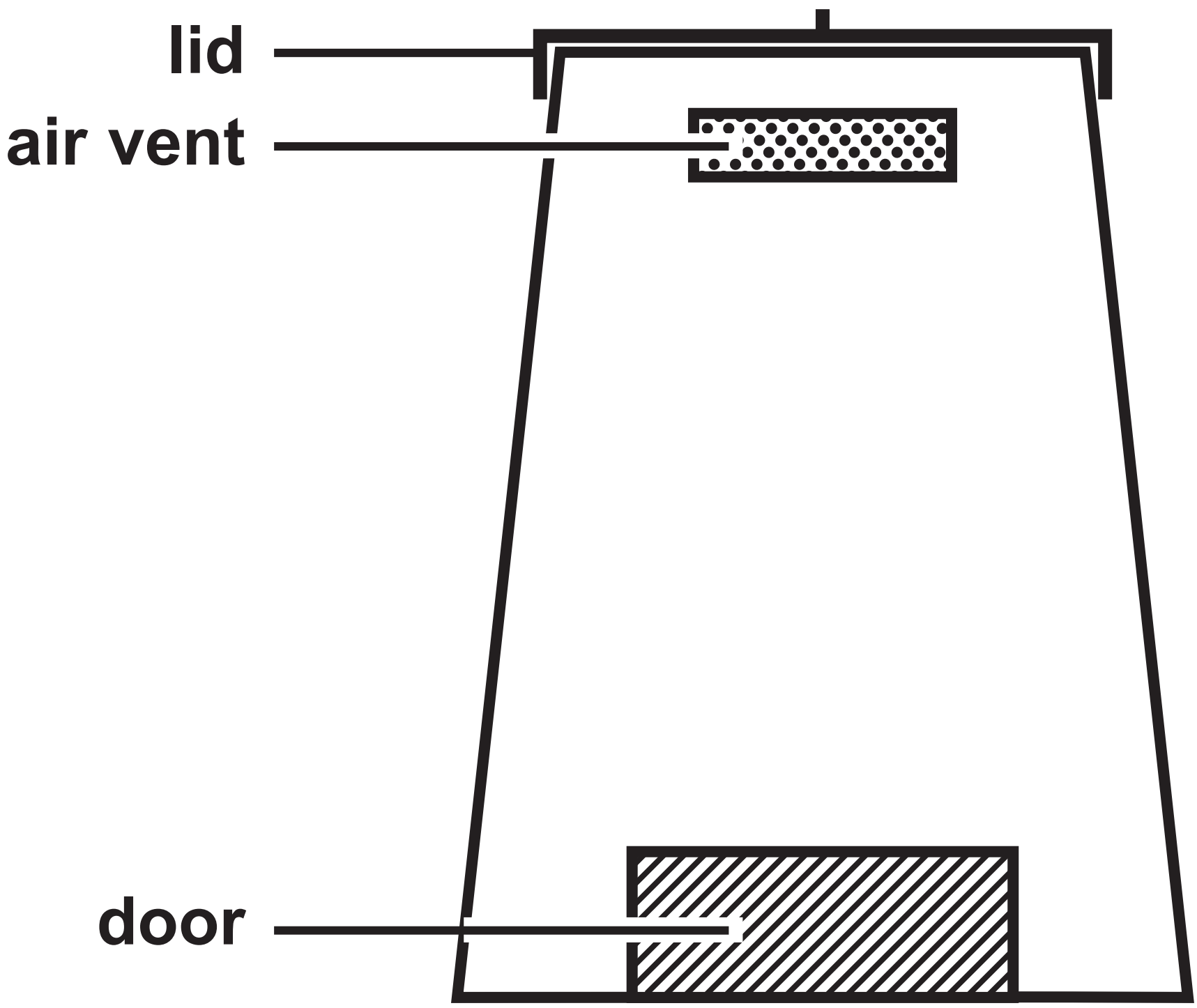

FIGURE 11

- add soil in between layers of vegetation

- mix the contents of the compost bin once a month to add air

- keep the lid on to prevent water entering

Question 8(a)(iii)

FIGURE 13

type of exercise	heart rate in bpm				
	0 minutes	5 minutes	10 minutes	15 minutes	20 minutes
running	90	156	168	180	180
walking	90	96	90	96	90

Question 9(a)

FIGURE 14

month	March	July
number marked in the first sample	18	12
size of the second sample	22	18
number of recaptured animals	8	10
population size	50	

Question 10

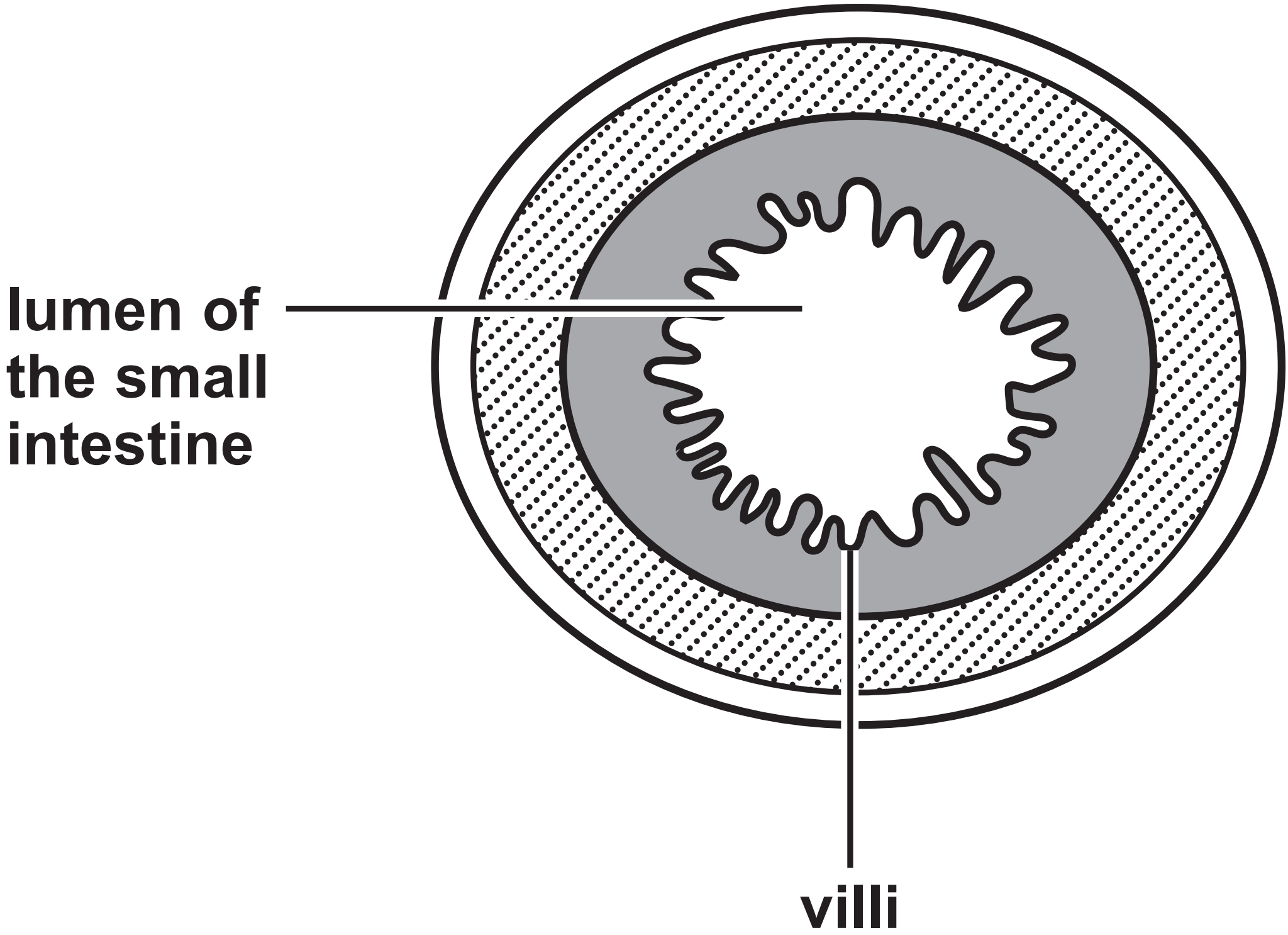

FIGURE 15

(b)(ii)

Question 1(b)
(Source adapted from: © Manfred Ruckszio/Shutterstock)

Question 3(a)
(Source adapted from: © The University of Kansas Medical Center)

Question 4
(Source adapted from: © Alila Medical Media/Shutterstock)

Question 5(a)
(Source adapted from: © Nigel Downer / Science Photo Library)

Question 10(b)(ii)
(Source adapted from: © Science Photo Library C047/6177)